Name: _____ Date: _____

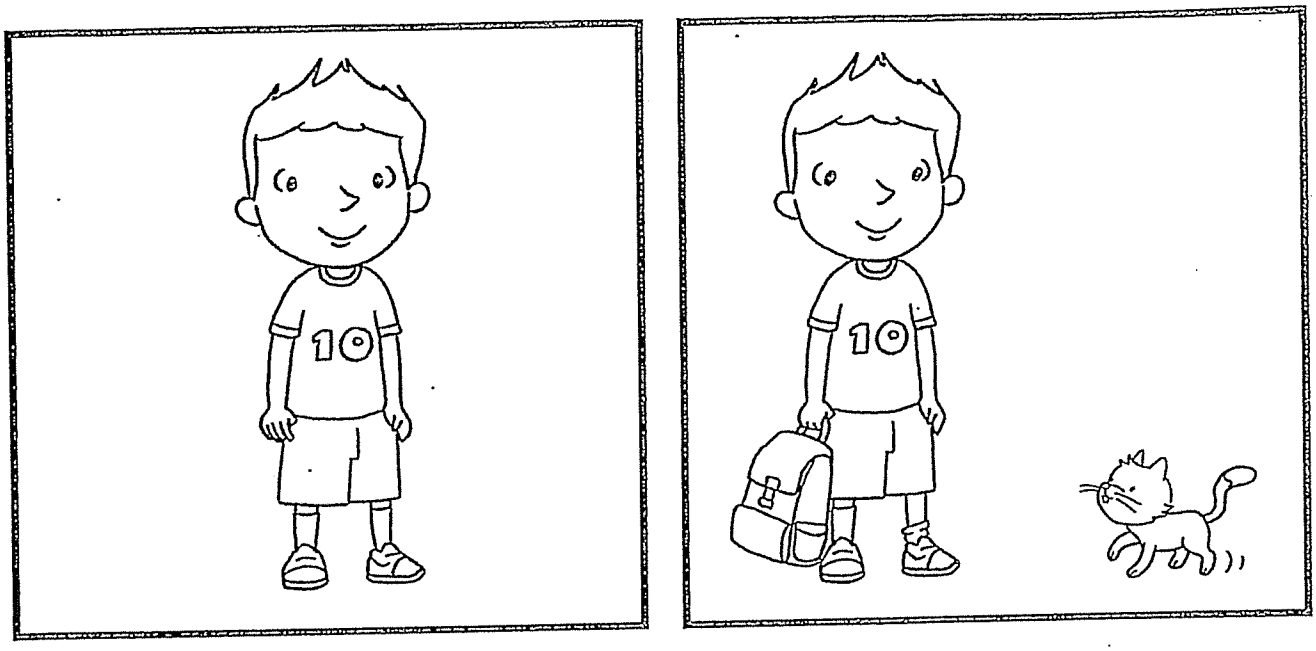

1 What is different? Circle.

2 _____ things are different.

3 Draw 5 balls.

© 2012 Marshall Cavendish International (Singapore) Private Limited. Copying is permitted; see page ii.

Name: _____ Date: _____

4 Pair.

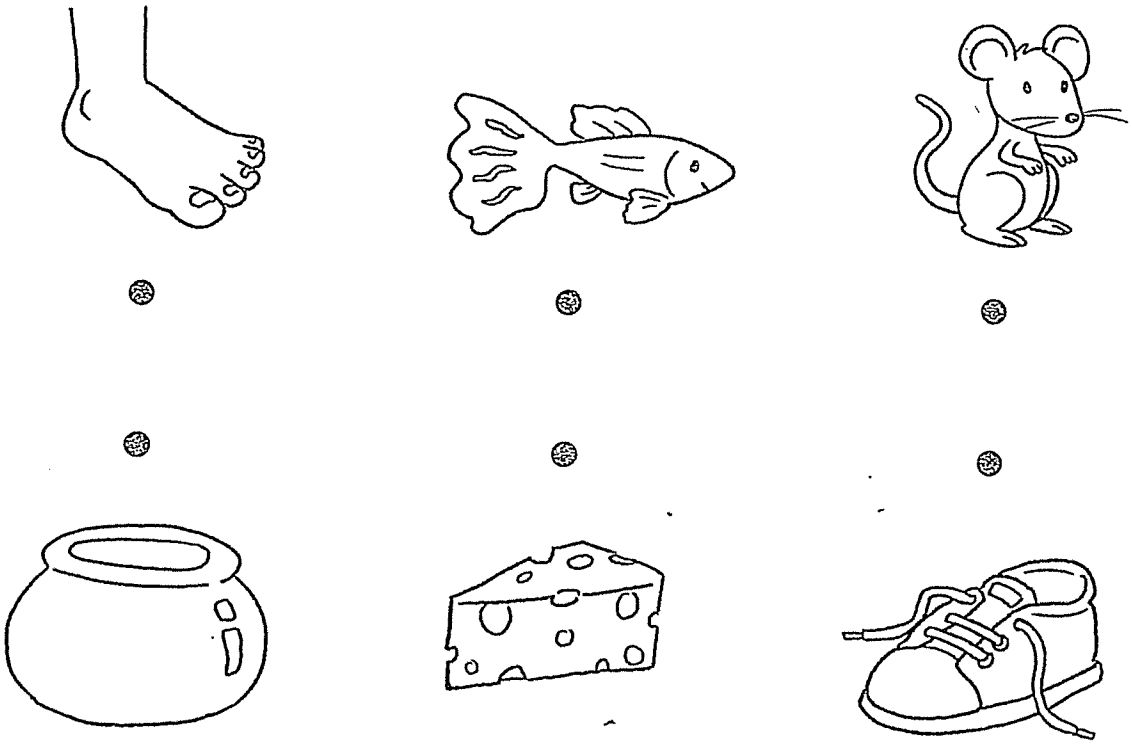

5 Circle the groups of 3.

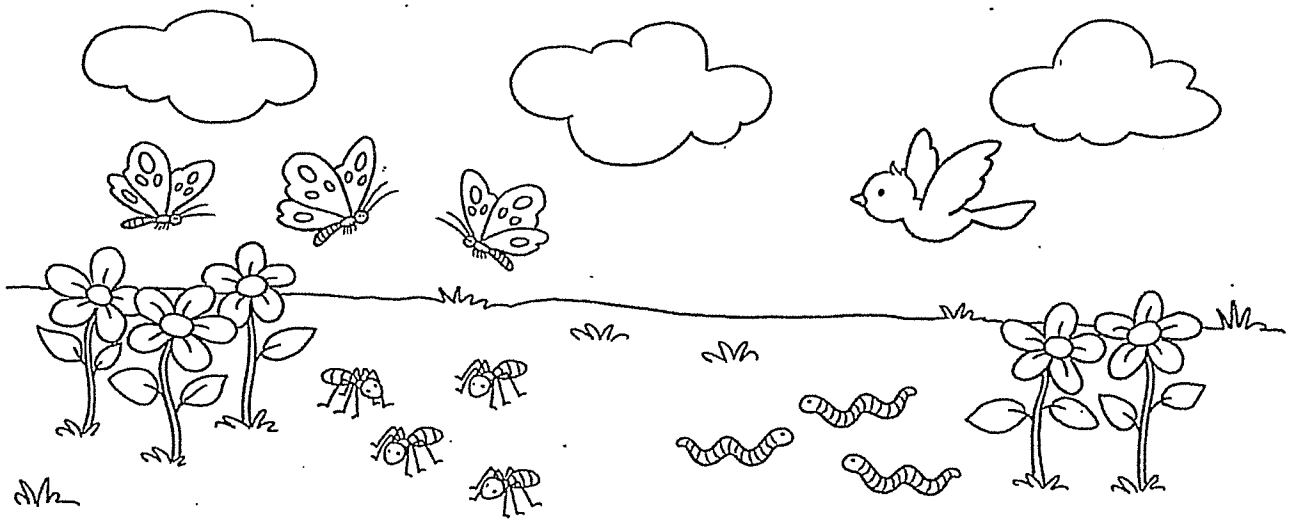

Copyright © 2009 Marshall Cavendish International (Singapore) Private Limited. Copying is permitted; see page ii.

Name: _____ Date: _____

6 What is missing? Complete the set.

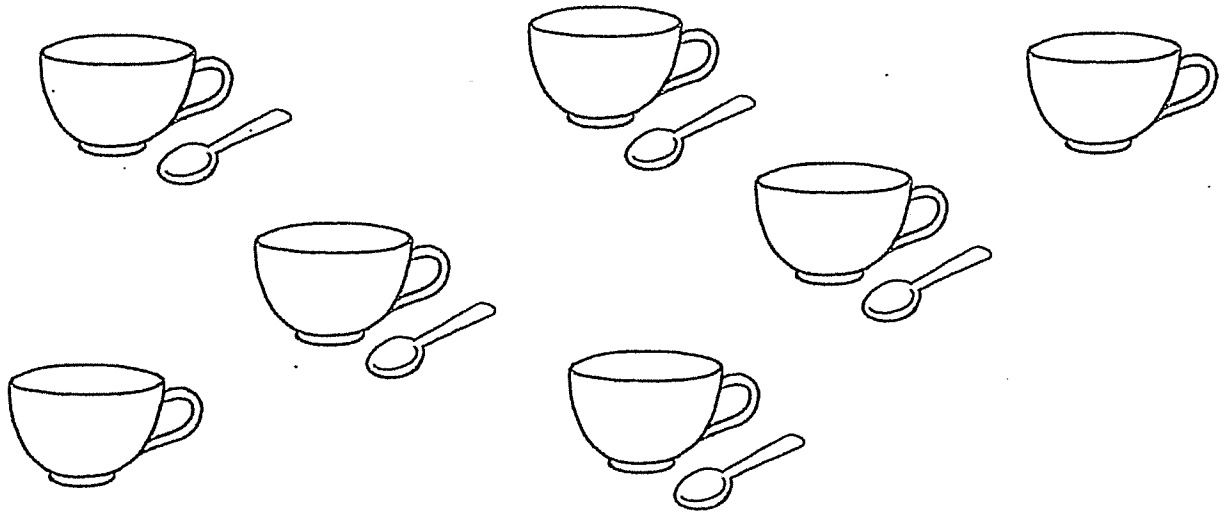

7 Write the missing numbers.

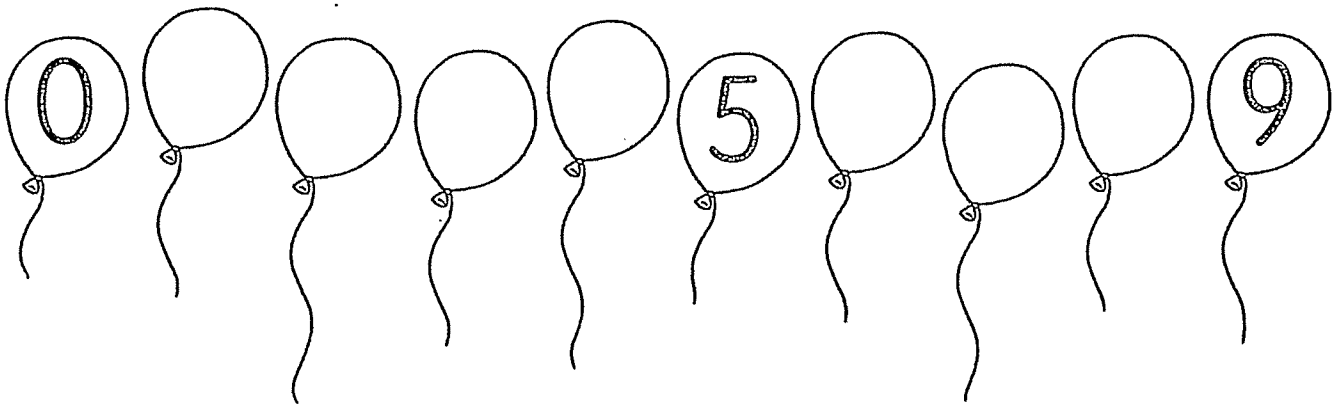

© 2012 Marshall Cavendish International (Singapore) Private Limited. Copying is permitted; see page ii.

Name: _____ Date: _____

8

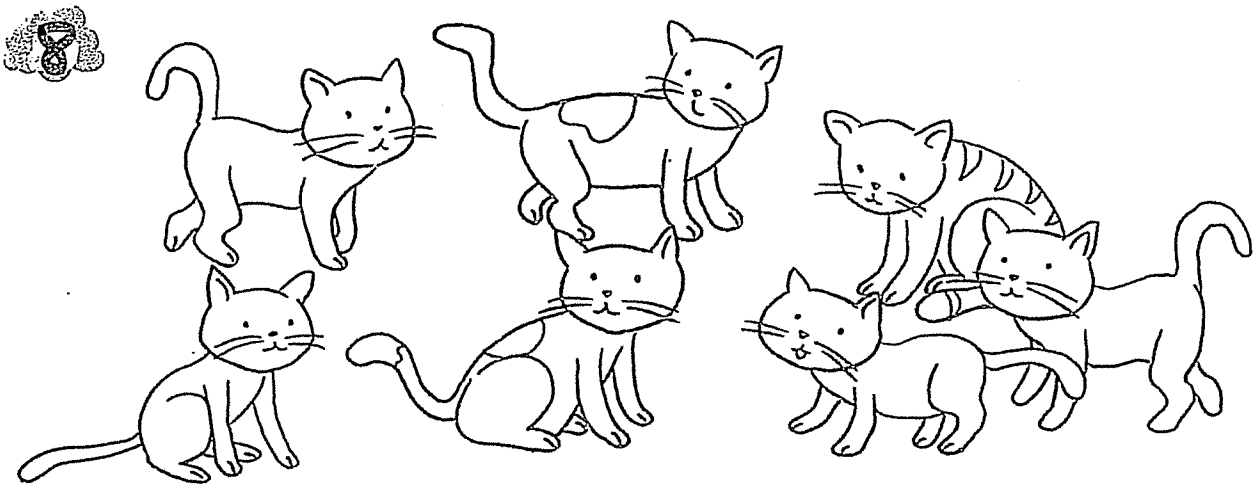

There are _____ cats.

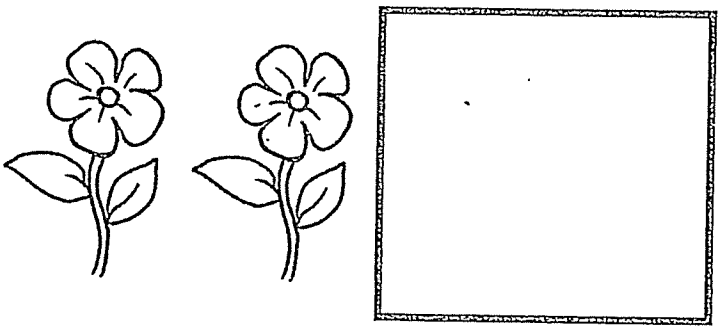

9

Draw one more.
How many in all?

_____

10

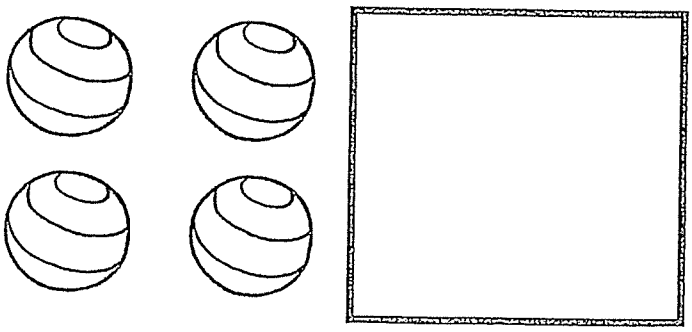

_____

Count and write.

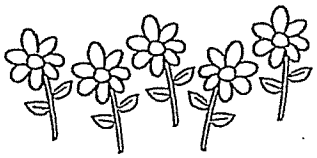 and 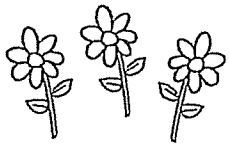 make 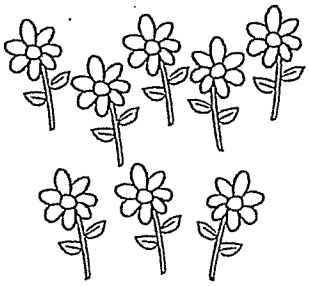

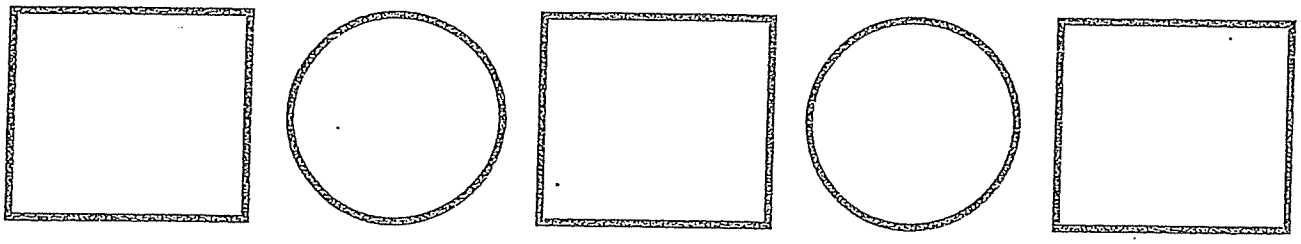

Name: _____ Date: _____

12 Which group has fewer than 4? Circle.

a.

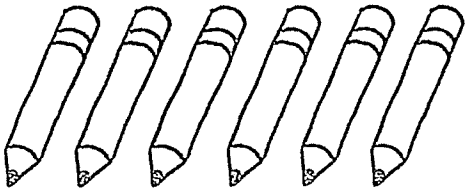

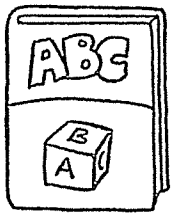

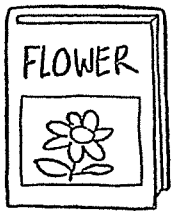

13. b. Which group has fewer than 6? Circle.

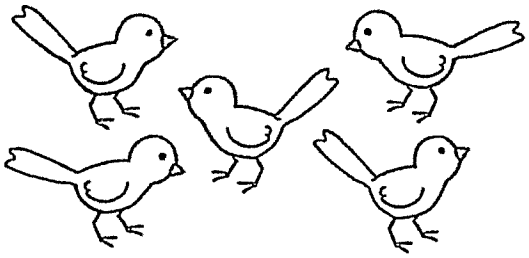

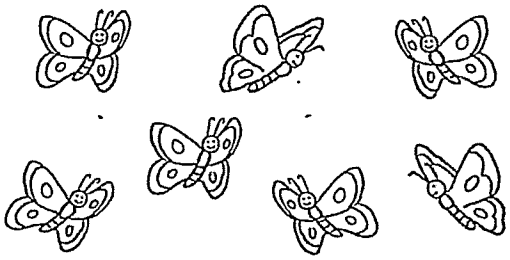

14 Draw a big ball.
Draw a small ball.

Big ball

Small ball

Name: _____ Date: _____

15

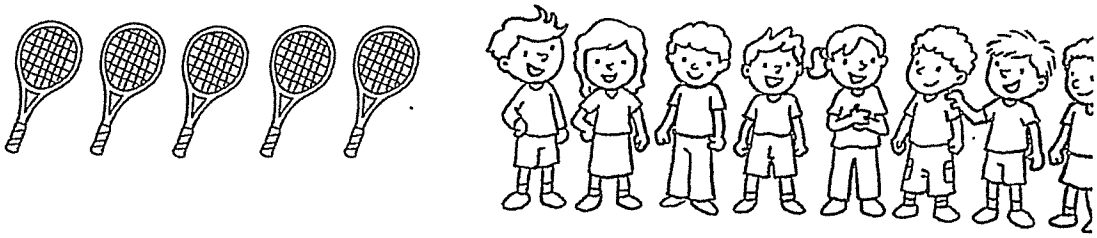

Each 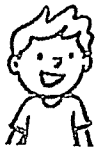 needs a 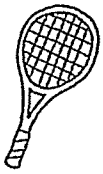 .

How many more 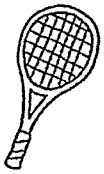 do we need? _____

16

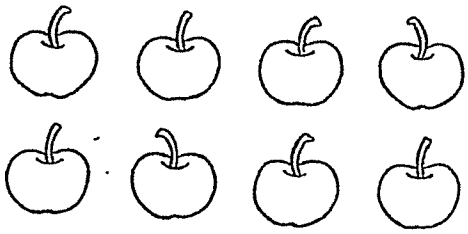

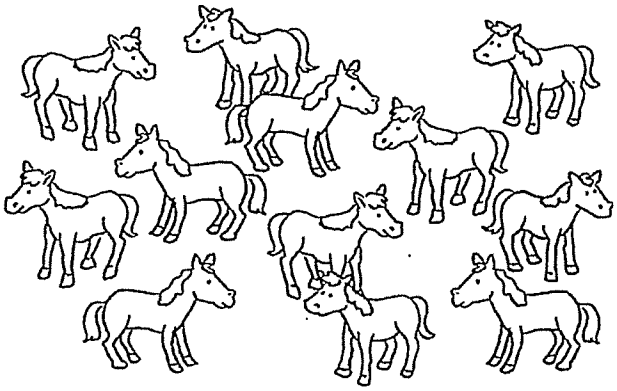

Each 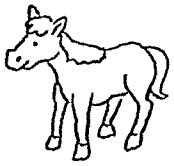 wants an 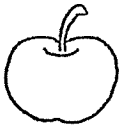 .

How many more 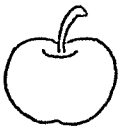 do we need? _____

Name: _____ Date: _____

17 Which shows a greater number? Circle.

a.

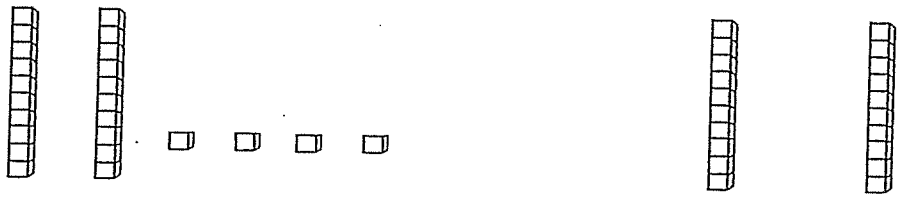

b.

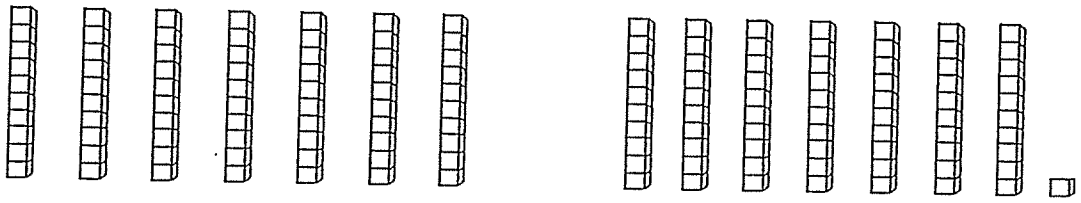

18 How many? Circle.

a.

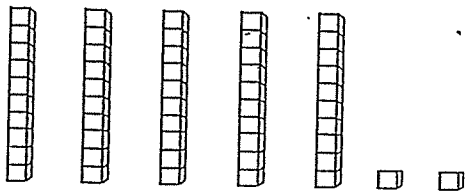

25 52 62

b.

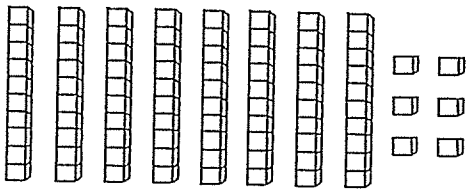

68 76 86

Name: _____ Date: _____

19

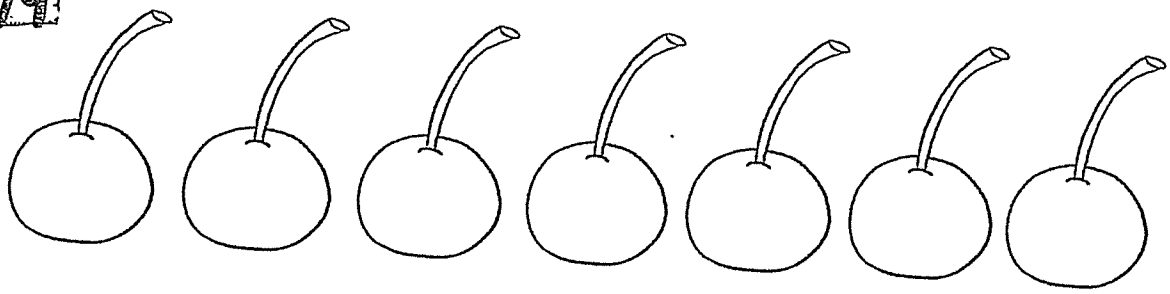

0	1	2	3	4	5	6	7	8	9	10

there are _____ cherries in all.

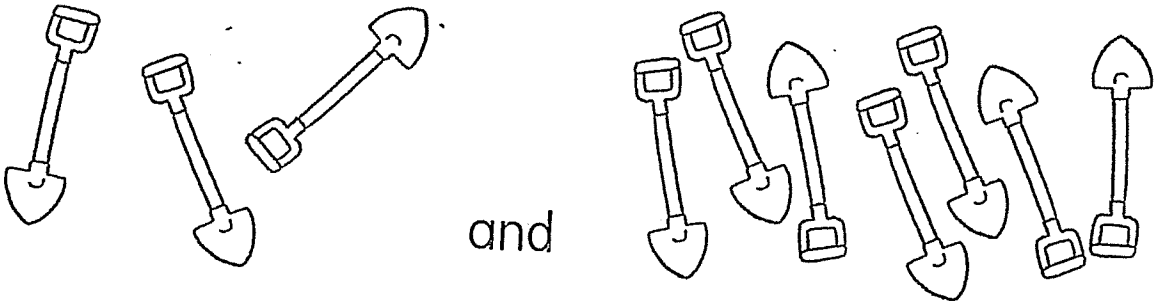

20 How many in all? Count and circle.

and

0	1	2	3	4	5	6	7	8	9	10

Name: _____ Date: _____

How many more to make 10?
Count and write.

21. 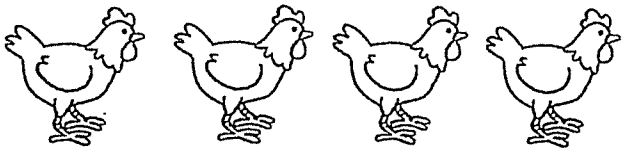

_____

22. 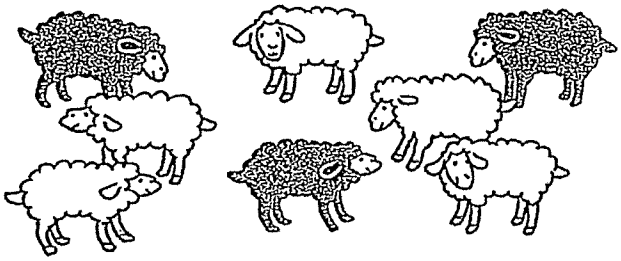

_____

How many more to make 10? Write.

23. 2

_____

24. 7

_____

Name: _____ Date: _____

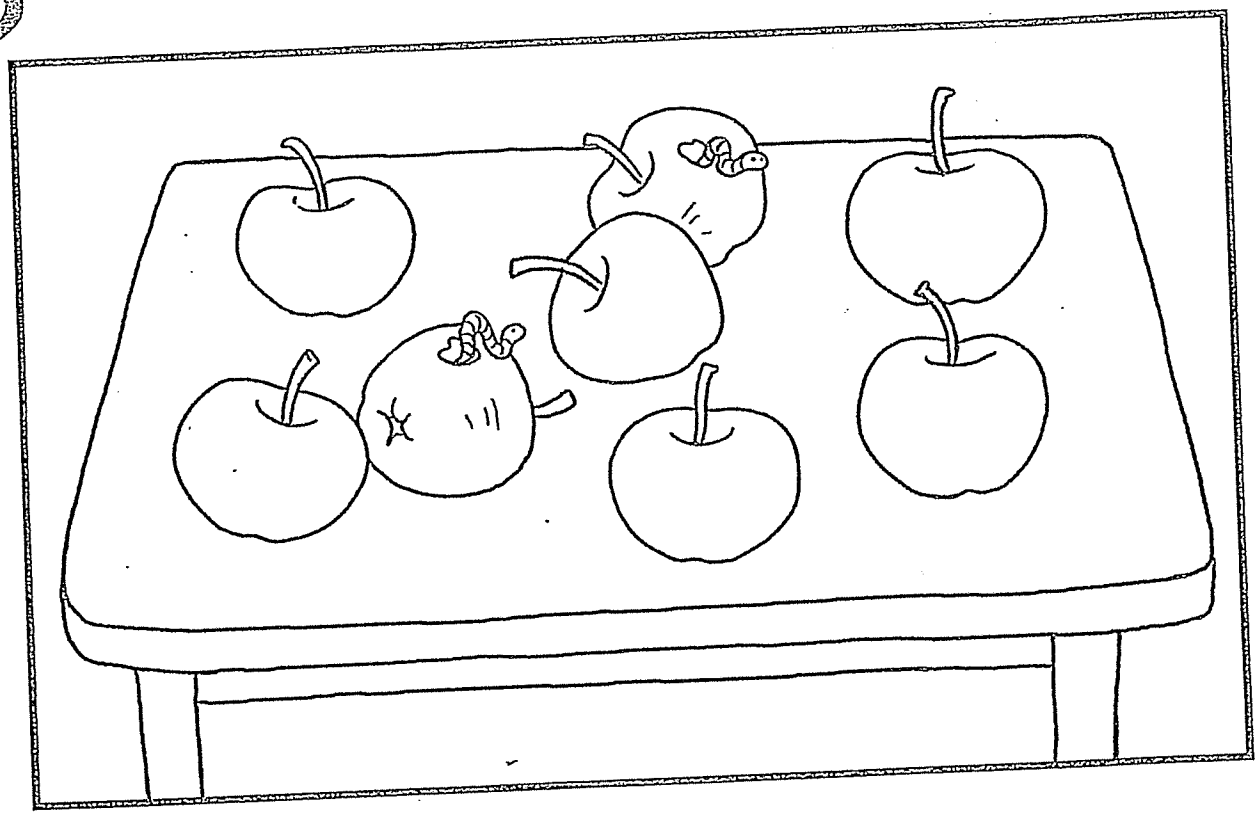

25 a. How many 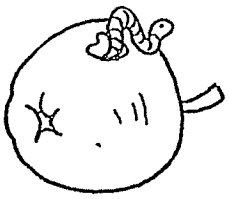 ? _____

26 b. How many 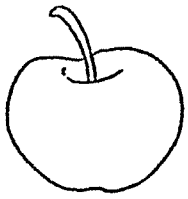 ? _____

27 c. How many apples in all? _____

28 d. How many more to make 10? _____

Name: _____ Date: _____

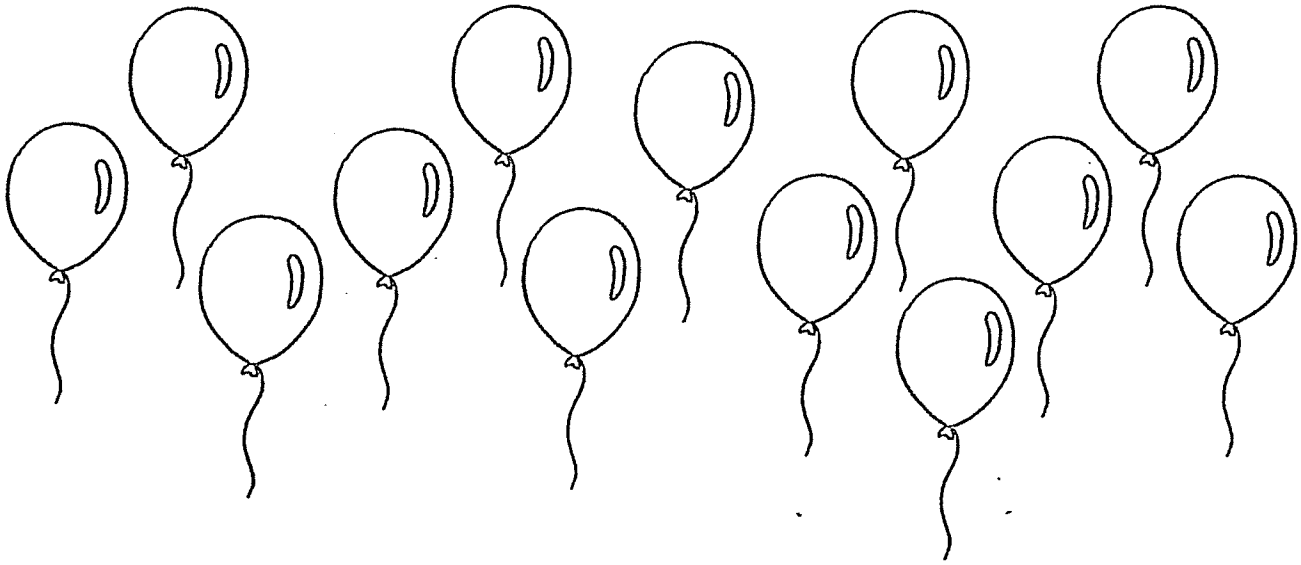

29 How many? Count and circle.

12 13 14

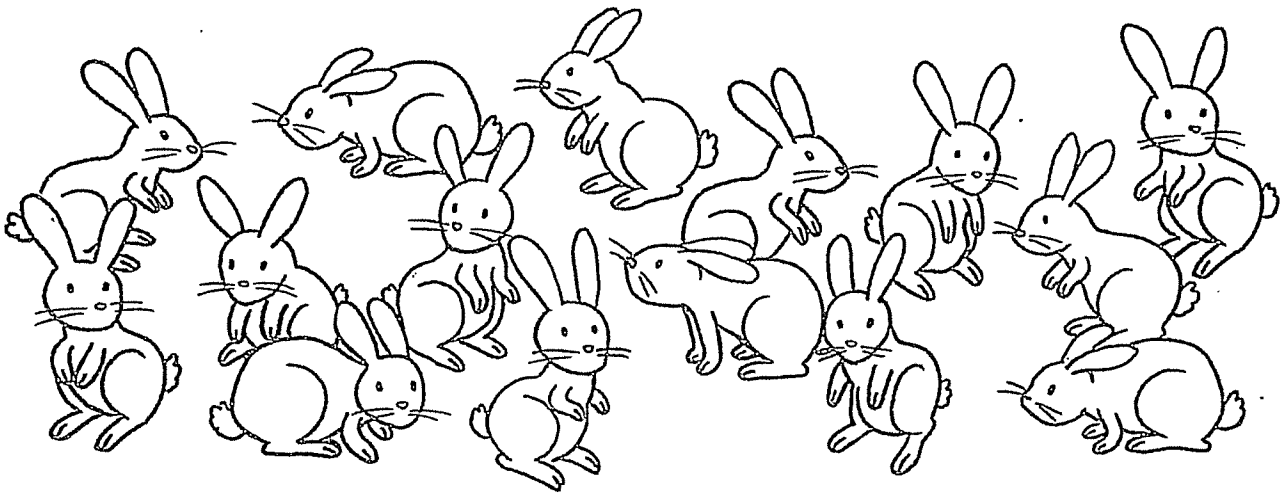

30 How many? Count and write.

There are _____ rabbits in all.

Name: _____ Date: _____

3P

a.

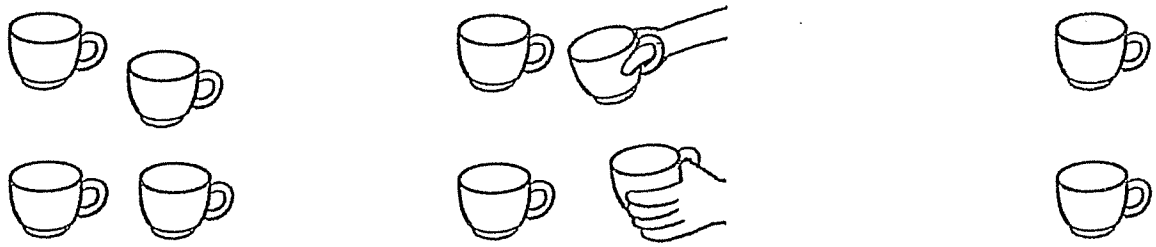

There are 4 cups.

Take away 2 cups.

How many are left?

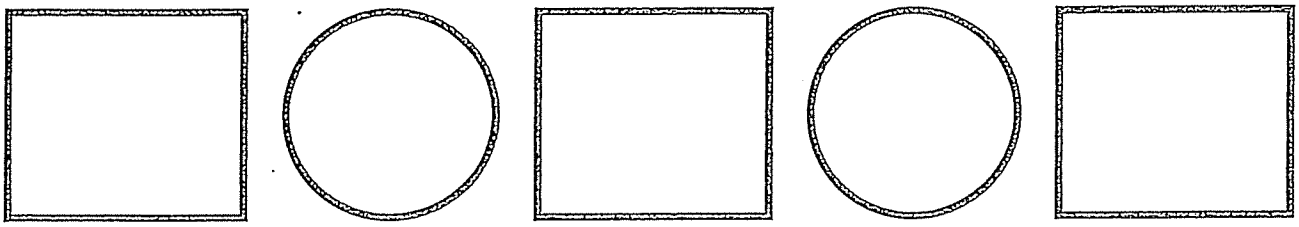

3Q

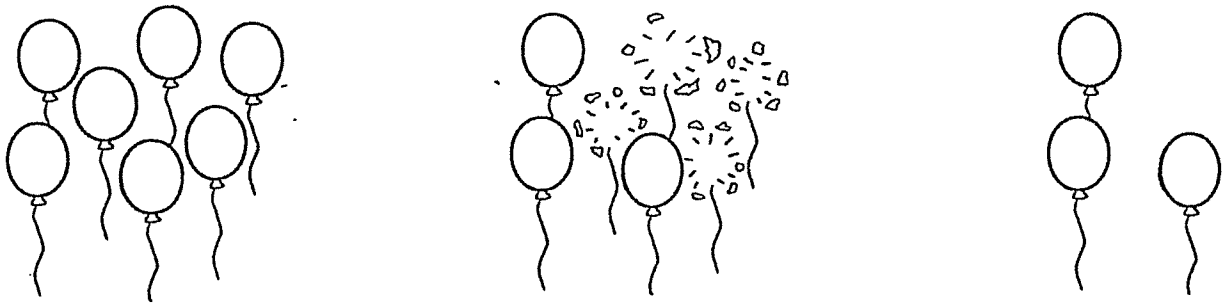

There are 7 balloons.

4 balloons burst.

How many are left?

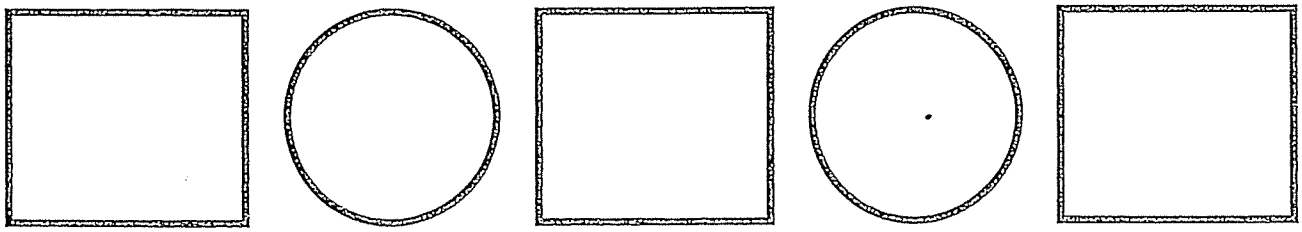

© 2012 Marshall Cavendish International (Singapore) Private Limited. Copying is permitted; see page ii.

Name: _____ Date: _____

33

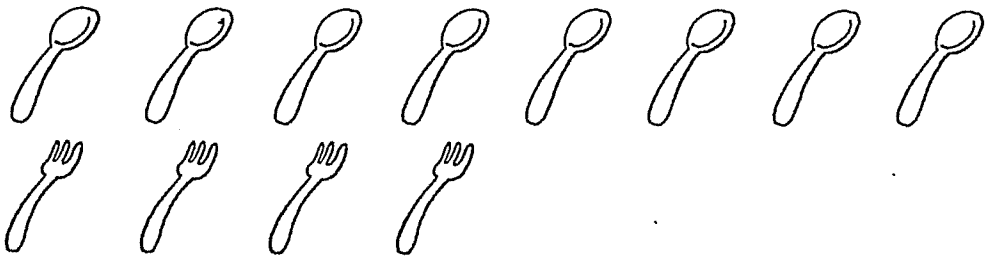

How many more 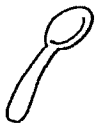 ? _____

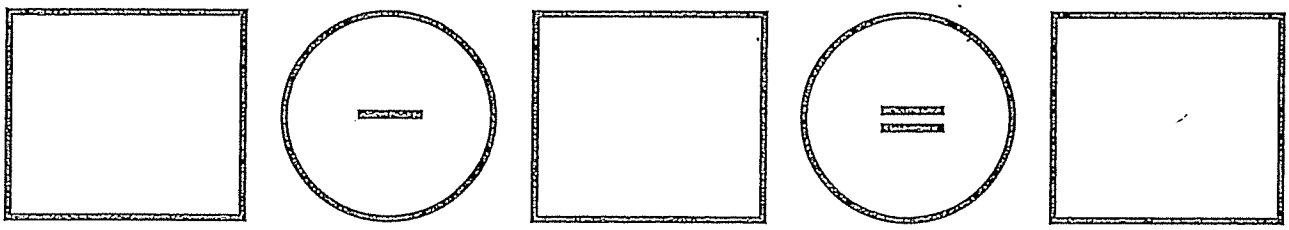

b.34.

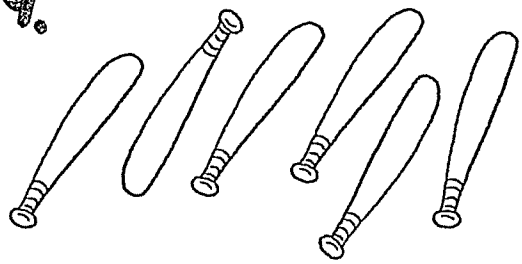

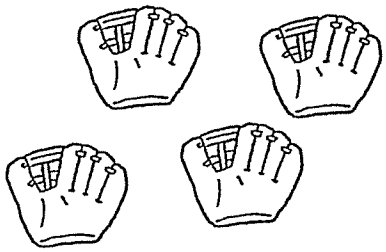

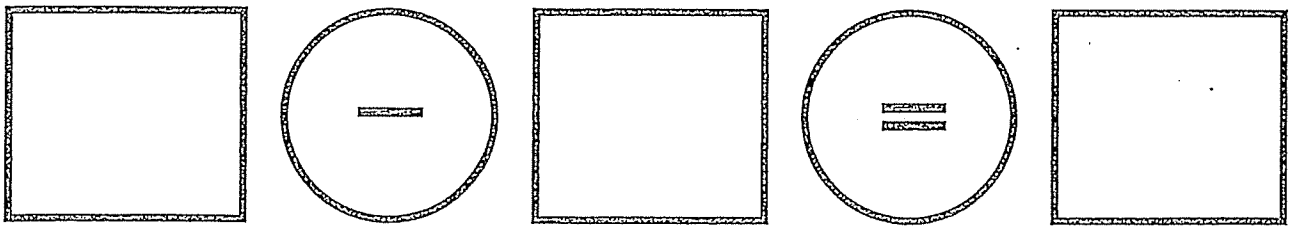

There are _____ more 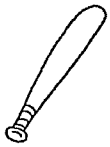 .

© 2012 Marshall Cavendish International (Singapore) Private Limited. Copying is permitted; see page ii.